Aim: How did geography affect the development of early civilizations ?

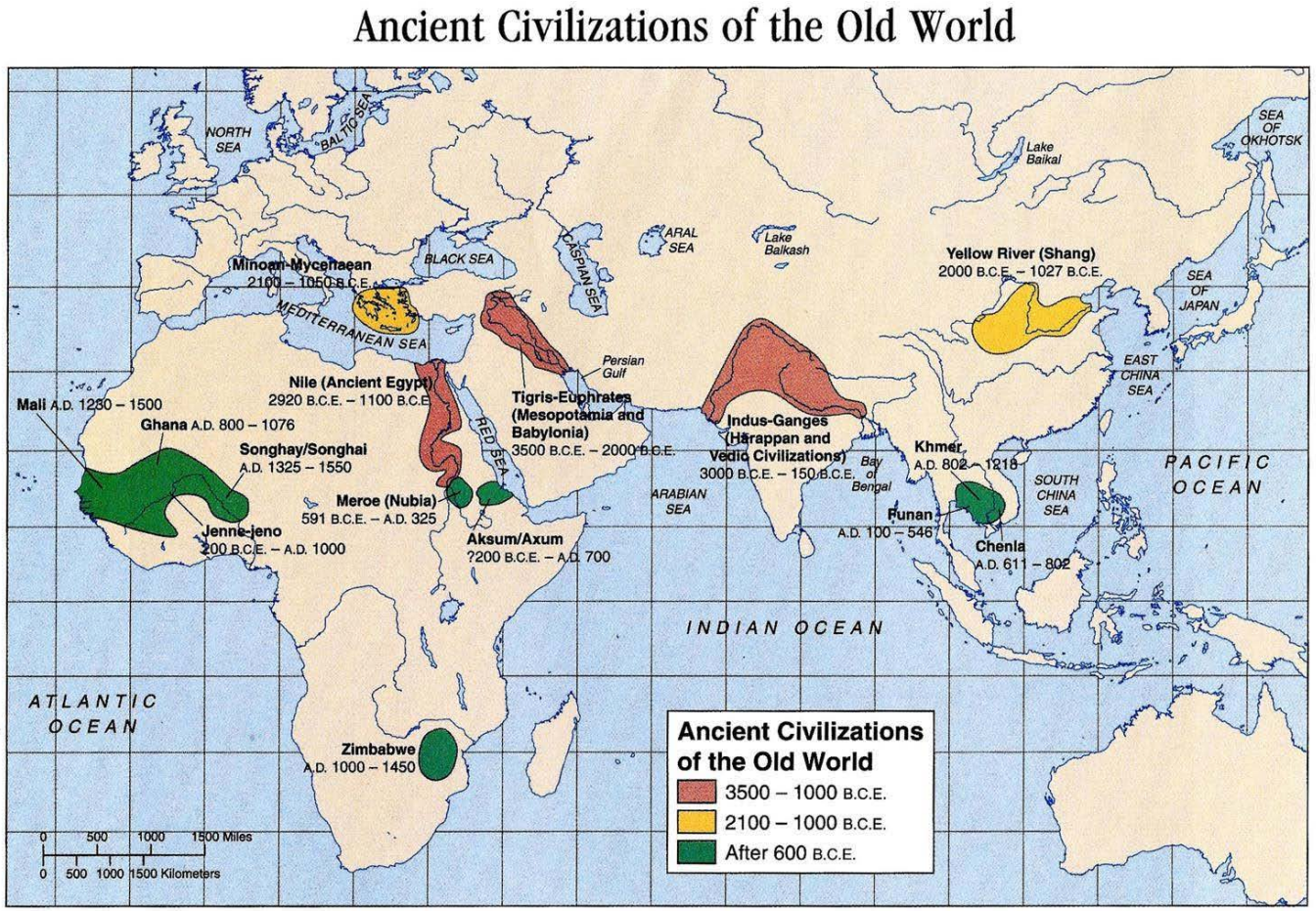

Do Now:

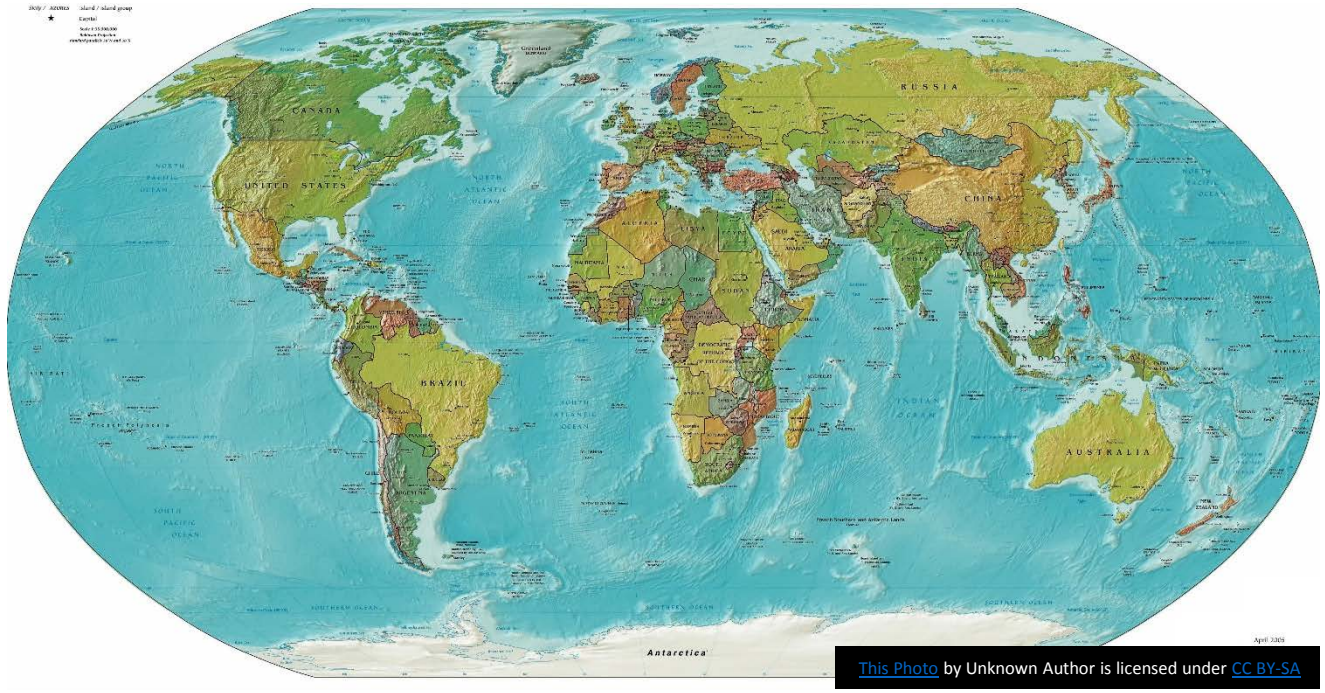

- Choose any place in the world where you would want to live.
    - Give 3 reasons for this choice.

This Photo by Unknown Author is licensed under CC BY-SA

- Why do people choose to live where they do?

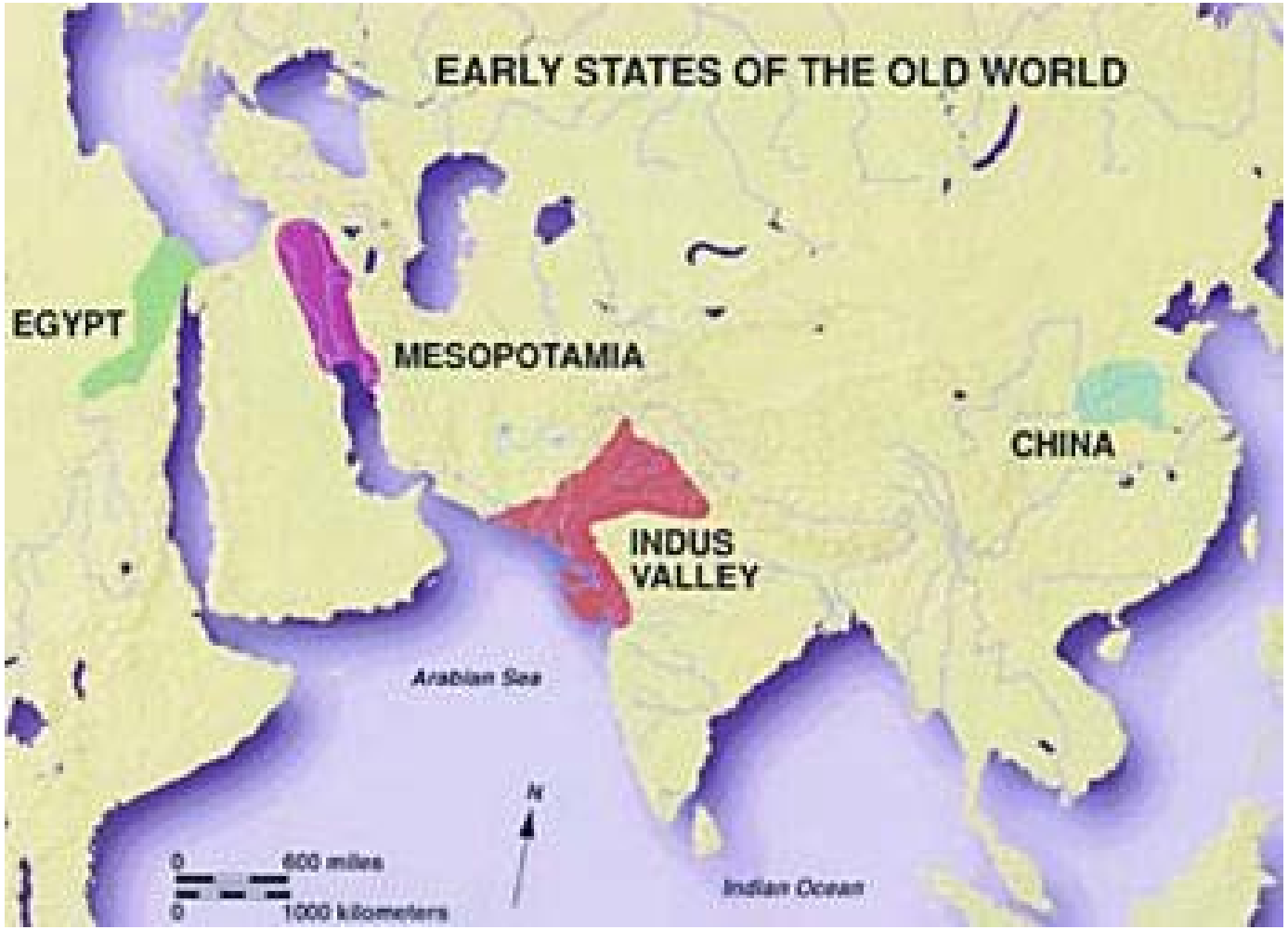

Lets go back 5,000 years ago, based on this map where did people choose to live?

EARLY RIVER VALLEY CIVILIZATIONS

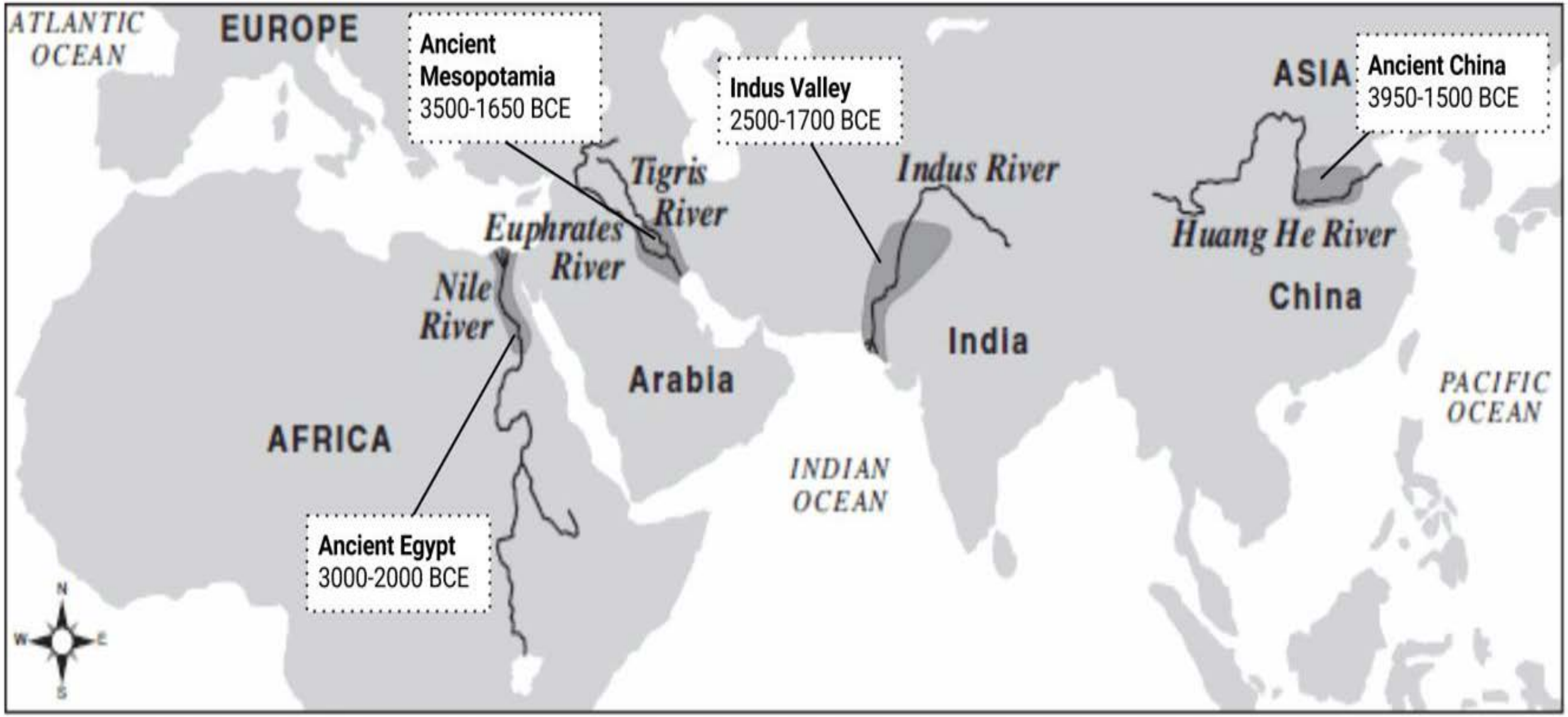

EARLY RIVER CIVILIZATIONS

- The first civilizations in human history which were located in river valleys.
  - Mesopotamia - Tigris and Euphrates Rivers
  - Egypt - Nile River
  - Indus Valley - Indus River
  - China - Huang He River

Rivers

Positive

- Food source
- Water source
- Transportation and travel
  - Cultural diffusion
- Irrigation – water source for crops

Negative

- Flooding
- Invasion/Attack

Irrigation

the act of supplying water to land or crops

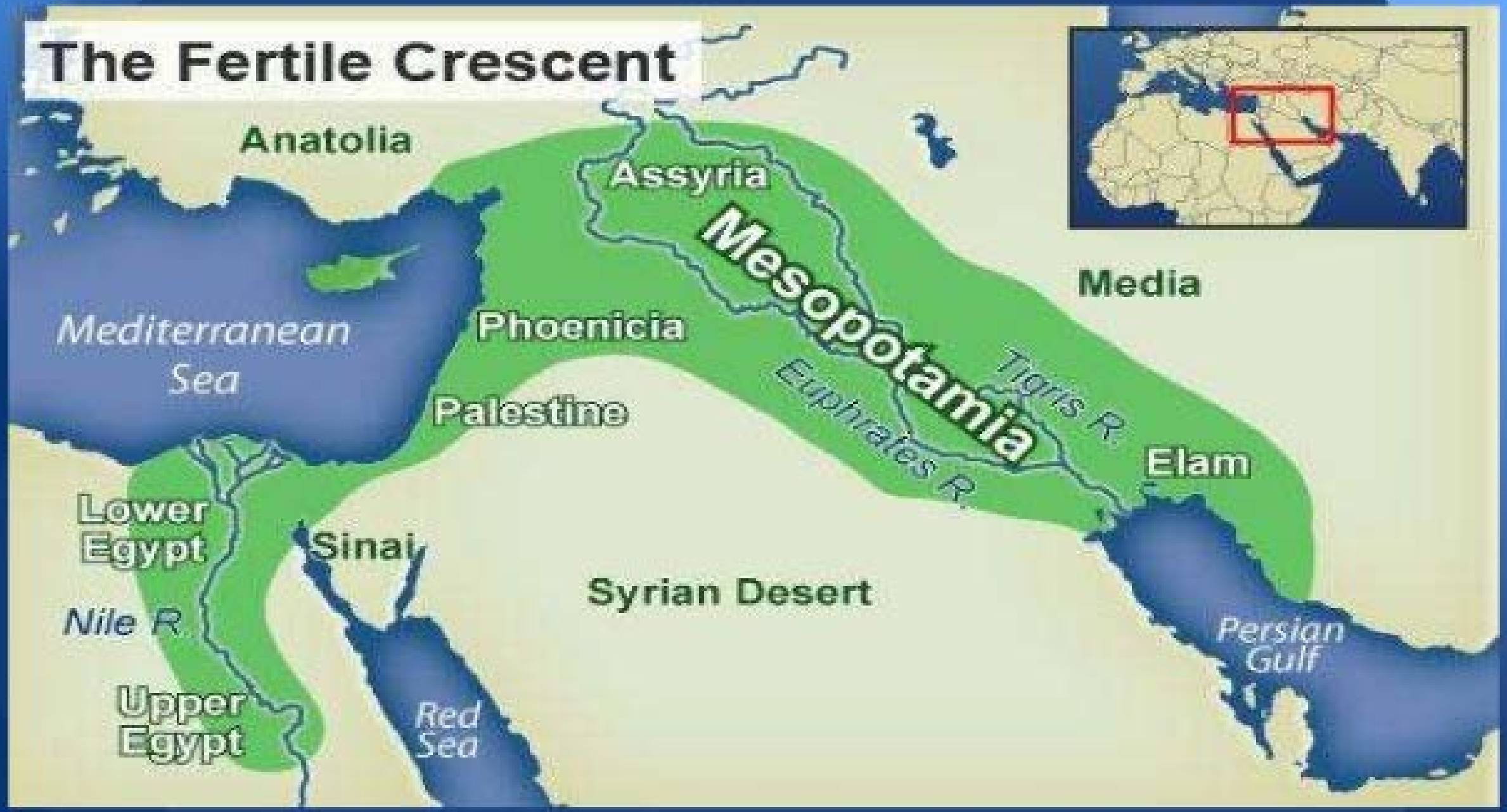
The Fertile Crescent
Anatolia
Assyria
Mesopotamia
Media
Mediterranean Sea
Phoenicia
Tigris R.
Euphrates R.
Palestine
Elam
Lower Egypt
Sinai
Syrian Desert
Nile R.
Persian Gulf
Upper Egypt
Red Sea

The Fertile Crescent

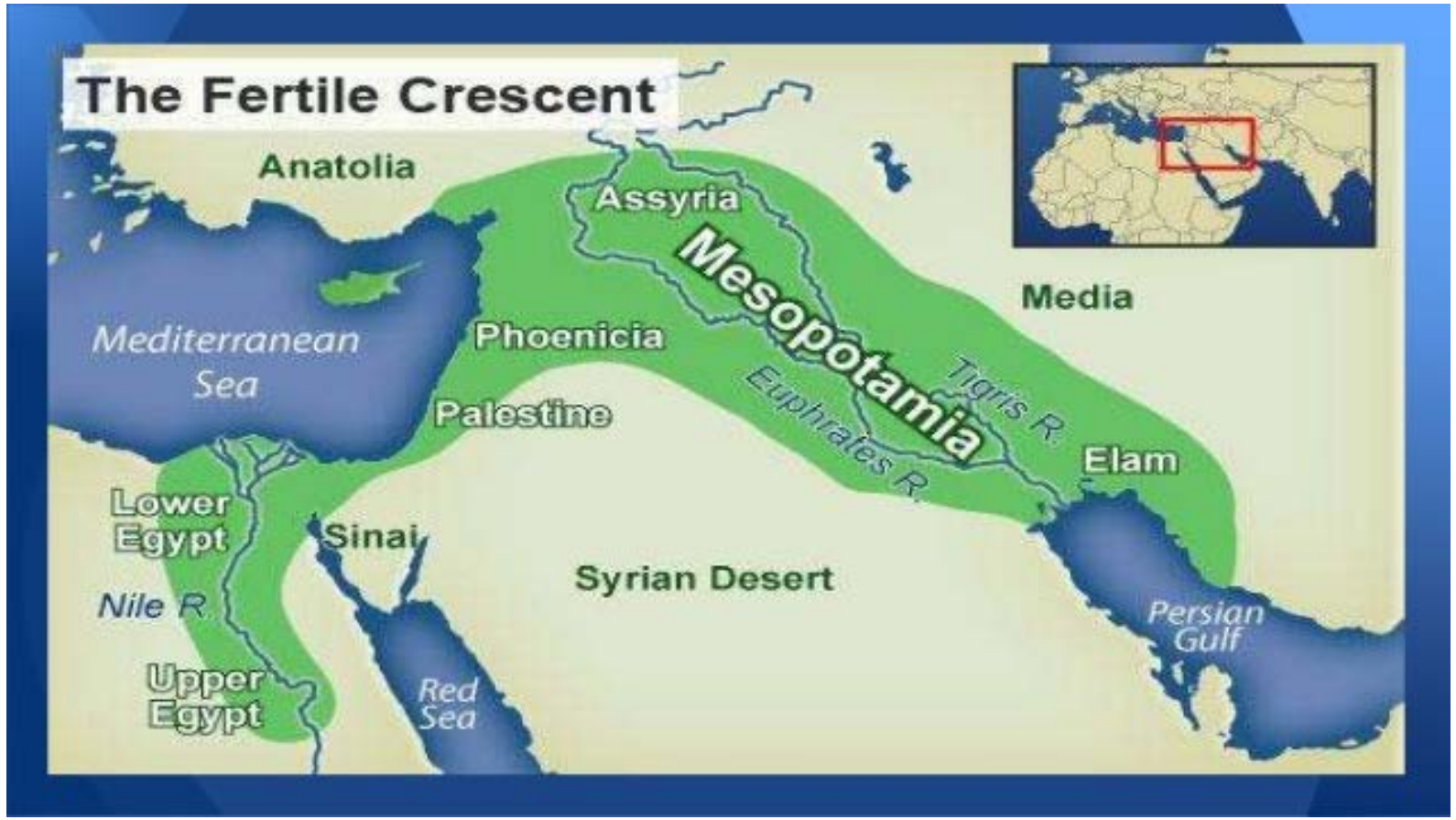

- Land between the rivers - Tigris and Euphrates

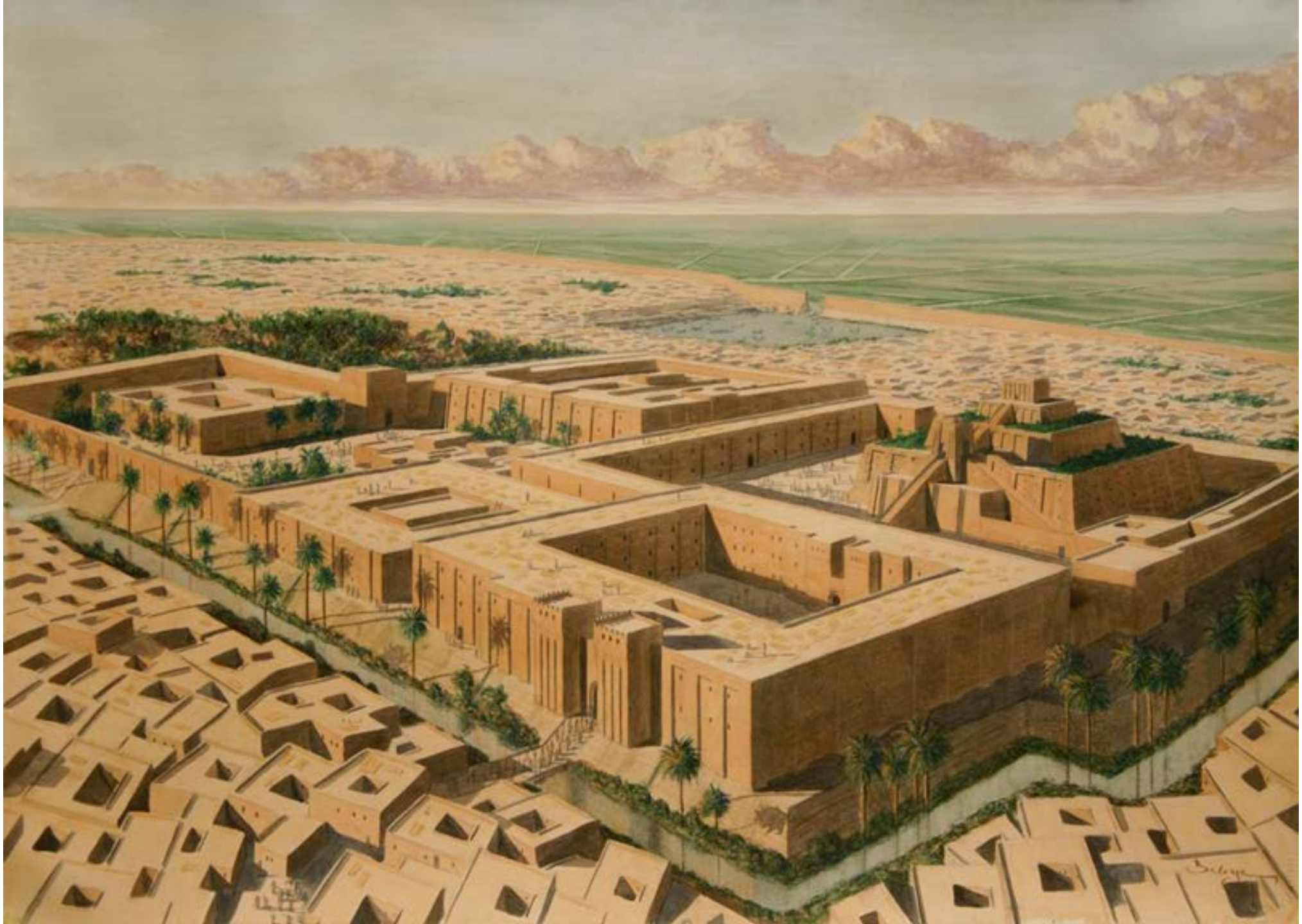

FERTILE CRESCENT

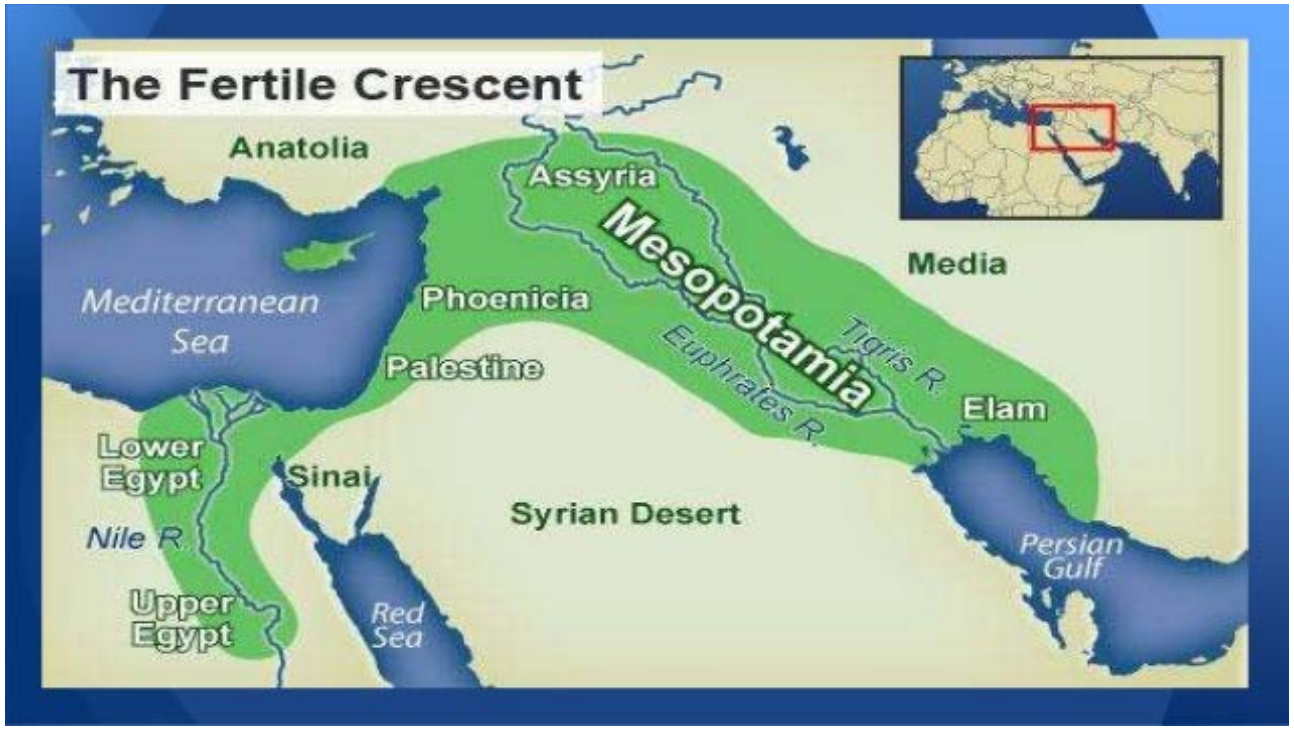

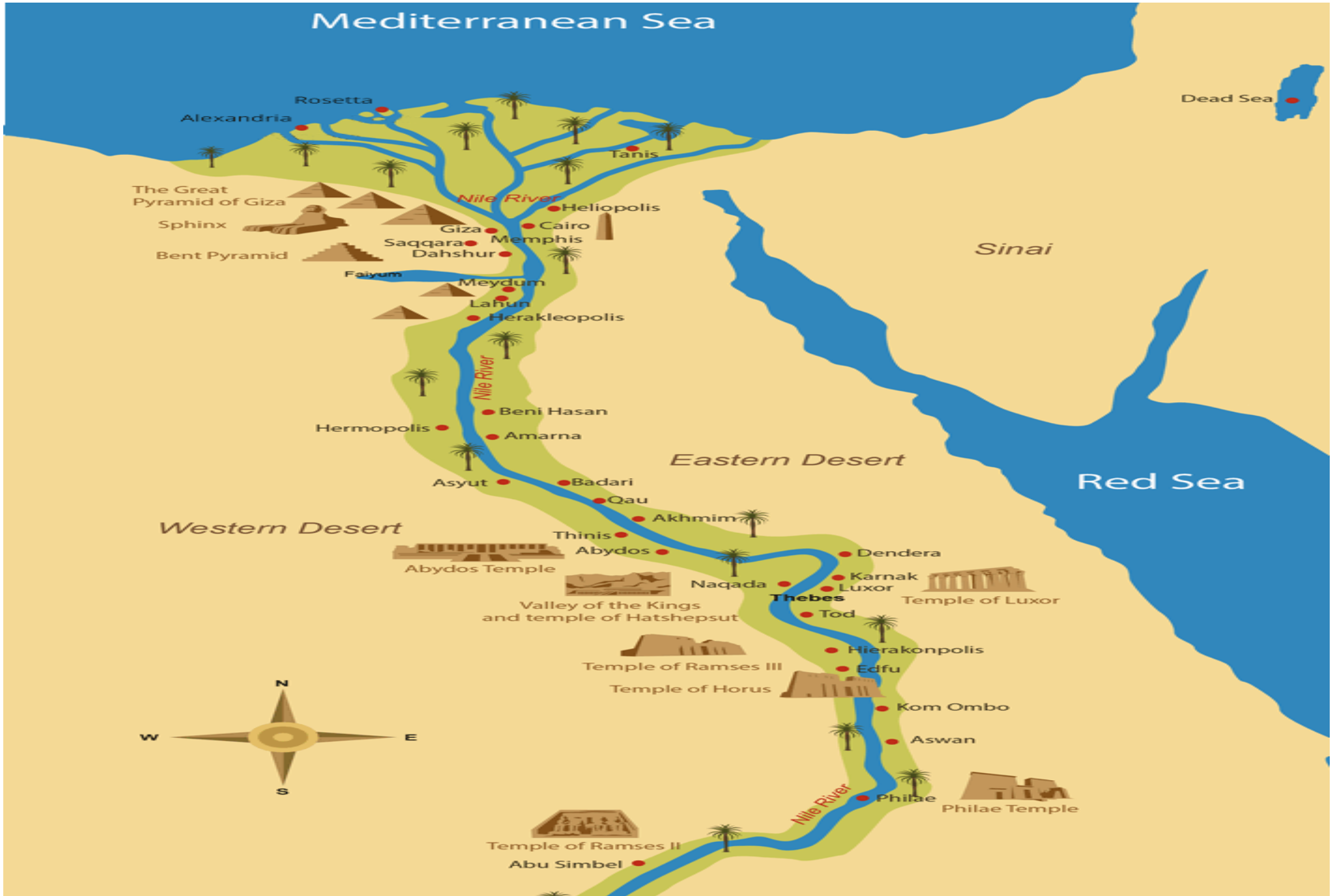

- An arc of rich farmland in the Middle East.
  - Mesopotamia
  - Ancient Egypt
- Known as the "Cradle of Civilization

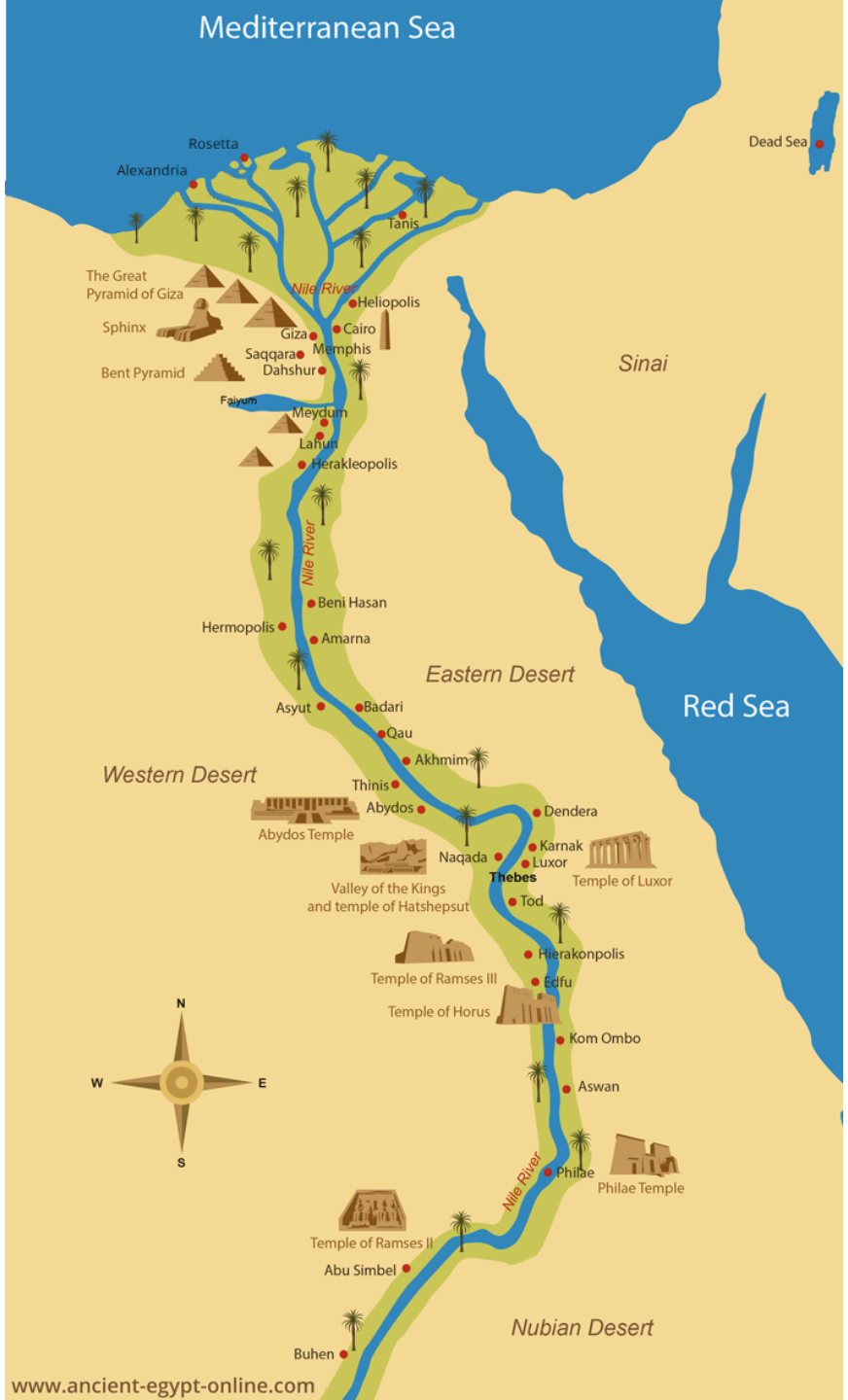

Mediterranean Sea
Dead Sea
Rosetta
Alexandria
Tanis
The Great
Pyramid of Giza
Nile River
Heliopolis
Sphinx
Giza
Cairo
Saqqara
Memphis
Bent Pyramid
Dahshur
Sinai
Faiyum
Meydum
Lahun
Herakleopolis
Nile River
Beni Hasan
Hermopolis
Amarna
Eastern Desert
Red Sea
Asyut
Badari
Qau
Akhmim
Western Desert
Thinis
Abydos
Dendera
Abydos Temple
Karnak
Naqada
Luxor
Thebes
Temple of Luxor
Valley of the Kings
and temple of Hatshepsut
Tod
Hierakonpolis
Temple of Ramses III
Edfu
Temple of Horus
N
W
E
S
Kom Ombo
Aswan
Nile River
Philae
Philae Temple
Temple of Ramses II
Abu Simbel

Mediterranean Sea
Dead Sea
Rosetta
Alexandria
Tanis
The Great
Pyramid of Giza
Nile River
Heliopolis
Sphinx
Giza
Cairo
Saqqara
Memphis
Bent Pyramid
Dahshur
Sinai
Faiyum
Meydum
Lahun
Herakleopolis
Nile River
Beni Hasan
Hermopolis
Amarna
Eastern Desert
Red Sea
Asyut
Badari
Qau
Akhmim
Western Desert
Thinis
Abydos
Dendera
Abydos Temple
Karnak
Naqada
Luxor
Thebes
Temple of Luxor
Valley of the Kings
and temple of Hatshepsut
Tod
Hierakonpolis
Temple of Ramses III
Edfu
Temple of Horus
N
W
E
S
Kom Ombo
Aswan
Nile River
Philae
Philae Temple
Temple of Ramses II
Abu Simbel
Nubian Desert
Buhen
www.ancient-egypt-online.com

Ur

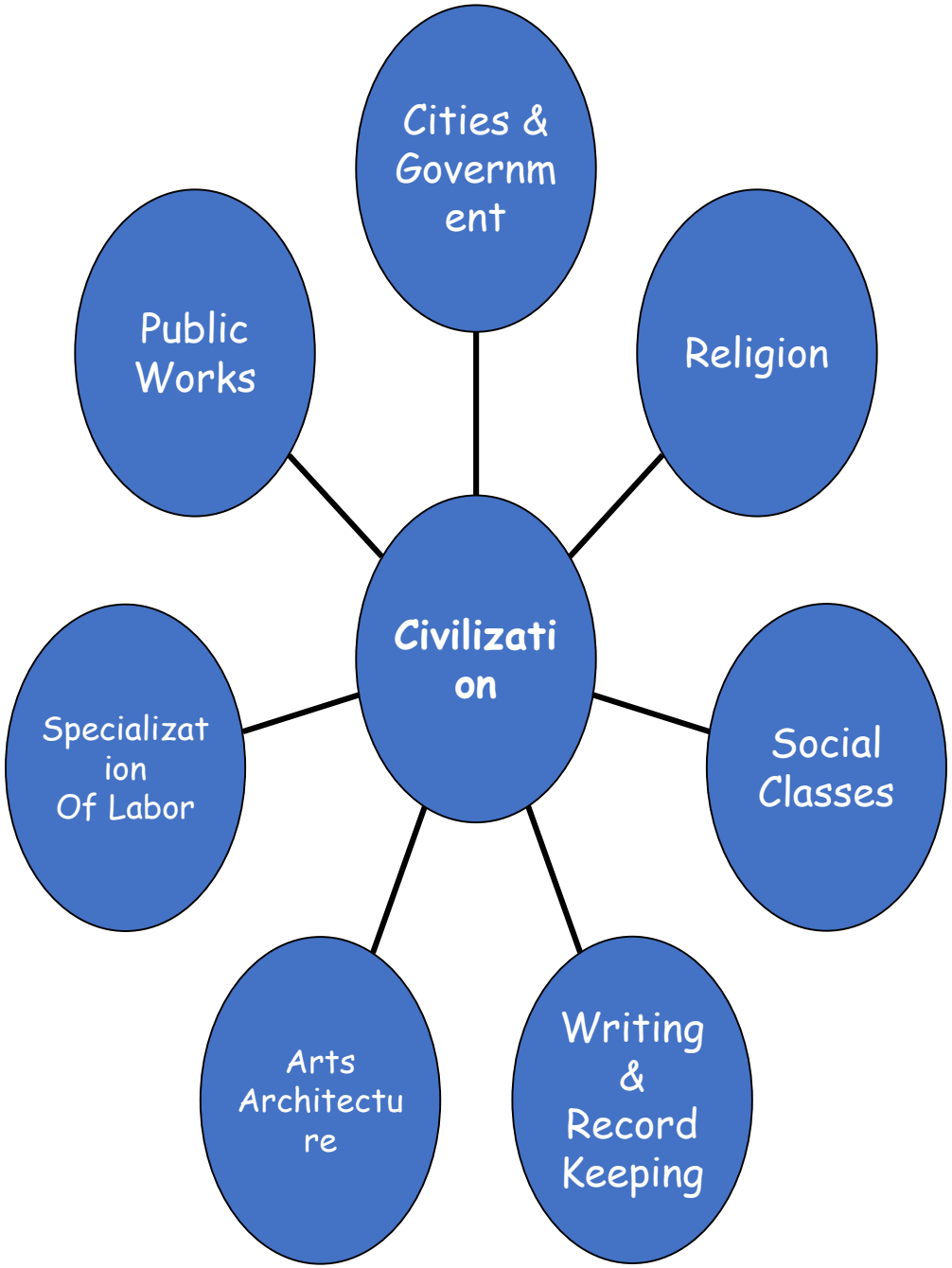

- City in Sumer made up of 30,000 people that was a high sophisticated civilization
- Social classes: Rulers/Priests held great power, wealthy merchants from trade, artists/artisans
- Large irrigation systems, food surpluses, thriving economy, and government officials to make sure the civilization runs smoothly.
- Bronze weapons for defense, thriving trade focus on bartering.
- Barter: trading goods for other goods instead of money.
- Religion: Large temples and rituals dealing with after life.

- What environments are necessary for agricultural development?

- Where did the first agricultural civilizations start?

Cities & Governm ent
Public Works
Religion
Civilizati on
Specializat ion Of Labor
Social Classes
Arts Architectu re
Writing & Record Keeping